The Great Fire of London Crack the Code

Aim: I can use addition and subtraction facts to solve problems.

1. Can you use your maths detective skills to work out which numbers these pictures represent?

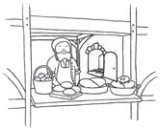 = ☐ 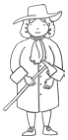 = ☐ 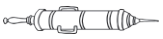 = ☐

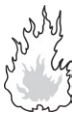 = ☐ 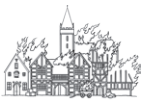 = ☐ 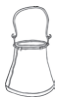 = ☐

5 + 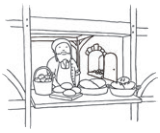 = 8

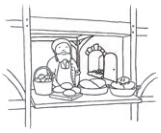 + 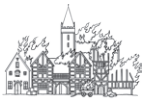 = 5

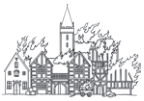 + 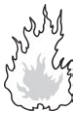 = 6

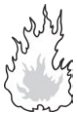 + 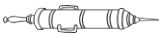 = 5

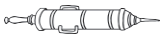 + 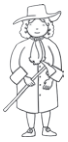 = 6

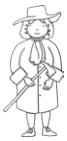 − 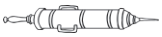 =

2. Which Great Fire of London image can't you work out from these facts? ☐

twinkl.co.uk

The Great Fire of London Crack the Code

3. Are these coded number sentences correct? Mark them with a tick or a cross.

a. 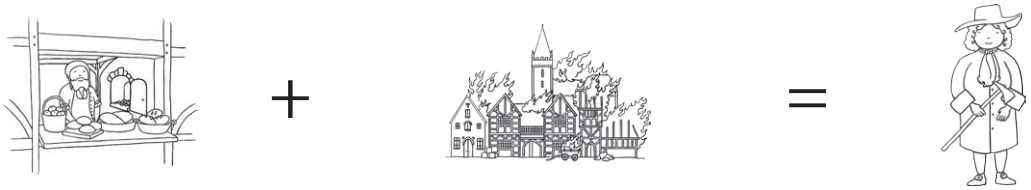

b. 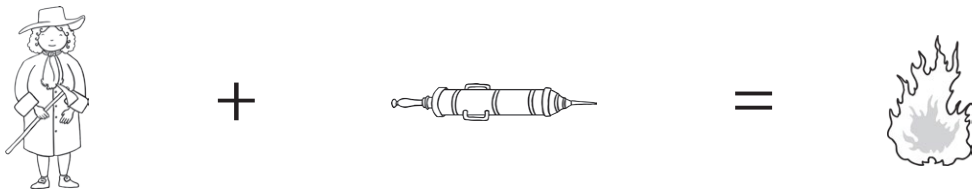

c. 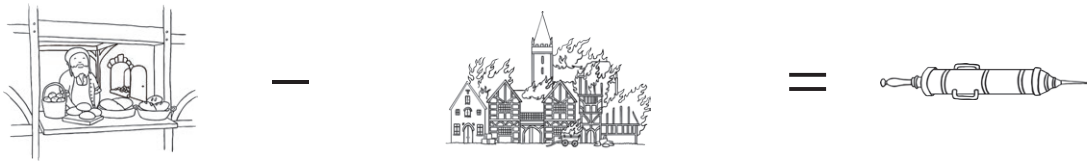

4.

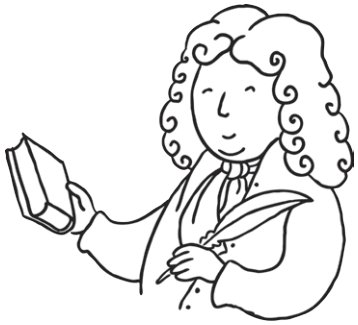

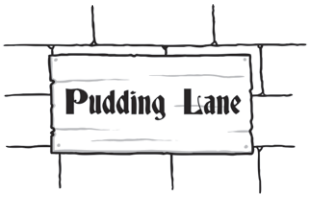

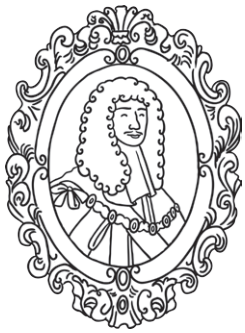

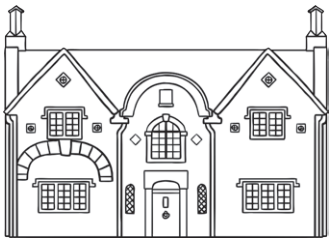

Make up values for these Great Fire of London images and write some of your own addition and subtraction sentences using your code.

twinkl.co.uk

The Great Fire of London Crack the Code Answers

Question	Answer
1. Can you use your maths detective skills to work out which numbers these pictures represent?	
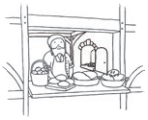	3
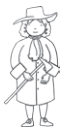	5
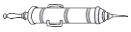	1
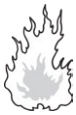	4
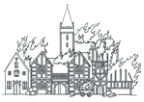	2
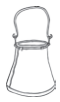	n/a

Question	Answer
2. Which Great Fire of London image can't you work out from these facts?	
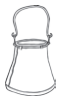	Leather Bucket / Bucket
3. Are these coded number sentences correct? Mark them with a tick or a cross.	
a	✓
b	✗
c	✓
4. Make up values for these Great Fire of London images and write some of your own addition and subtraction sentences using your code.	
	Multiple answers possible.