1.

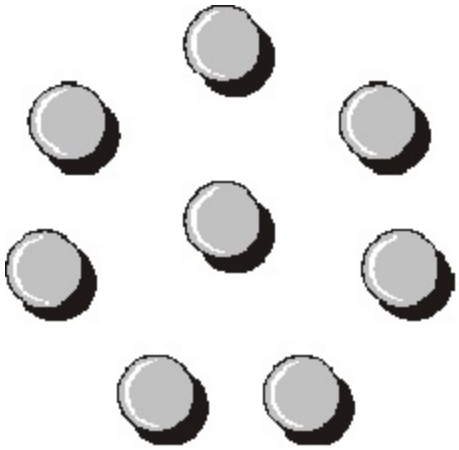

Amy ate $\frac{1}{4}$ of these chocolate buttons.

How many did she eat?

1 mark

2.

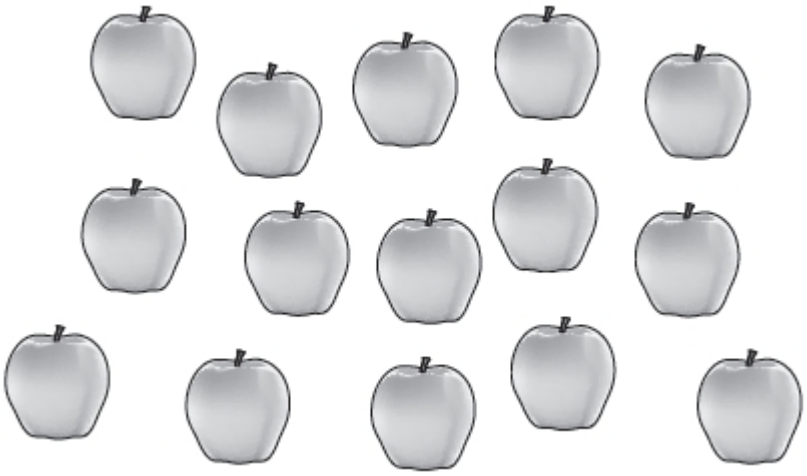

Circle $\frac{1}{3}$ of the apples below.

1 mark

3. Write the number which is half of **38**

1 mark

4. Sarah has a bag of 24 marbles.

$\frac{1}{3}$ of the marbles are red.

How many marbles are red?

1 mark

5. Boris cuts a cake into 8 equal pieces.

Boris eats $\frac{4}{8}$ and Simon eats $\frac{3}{8}$ of the cake.

What fraction of the cake is left?

1 mark

6. **Fractions**

Write the missing numbers.

$\square = \frac{1}{2}$ of 16

1 mark

double $\square = \frac{1}{2}$ of 16

1 mark

7. **Money**

(a) Work out $\frac{3}{4}$ of **£8**

£

1 mark

(b) Work out $\frac{3}{5}$ of **£10**

£

1 mark

(c) Is $\frac{2}{3}$ of **£15** the same amount as $\frac{1}{3}$ of **£30**?

Tick (✓) Yes or No.

Yes ☐ No ☐

Explain how you know.

1 mark

8.

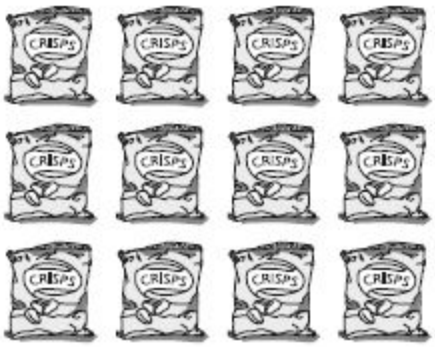

A shop has 12 bags of crisps.

It sells $\frac{1}{4}$ of the bags.

How many bags of crisps did the shop **sell**?

bags

1 mark